Introduce capacity and volume

1

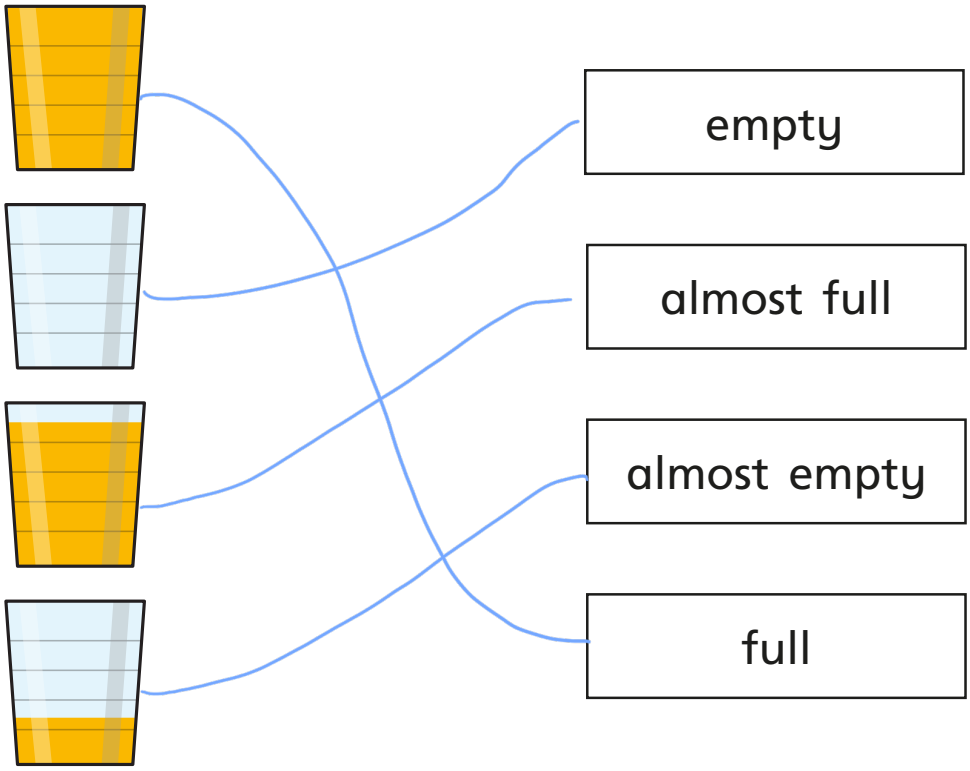

a) Match the picture to the label.

b) Show 'almost full' and 'almost empty' another way.

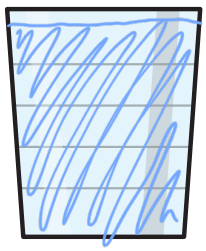

almost full

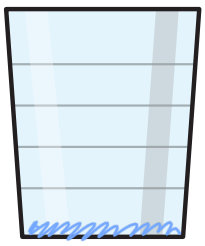

almost empty

2

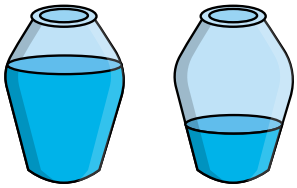

Choose a word to complete the sentence.

more | less

A B

A has more than B.

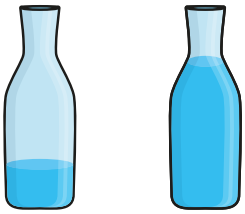

A B

A has less than B.

3

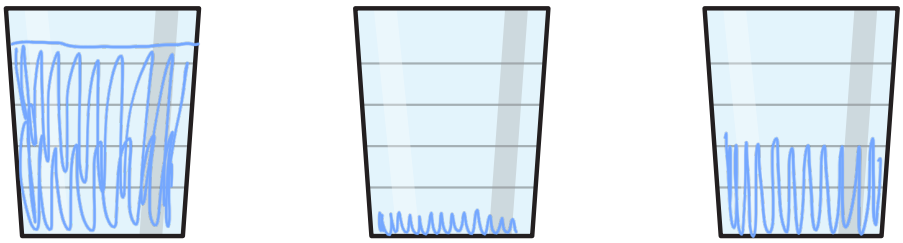

Show the volume in each glass.

- A is nearly full.
- B is nearly empty.
- A has more than C.
- C has more than B.

A B C

Compare answers with a partner.

© White Rose Maths 2019