Unit fractions

1 Complete the sentences for each shape.

a)

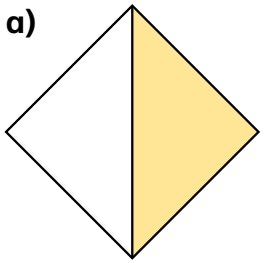

There are 2 equal parts.

There is 1 part shaded.

$\frac{1}{2}$ is shaded.

b)

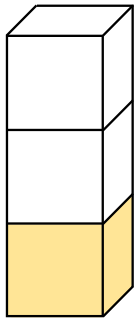

There are 3 equal parts.

There is 1 part shaded.

$\frac{1}{3}$ is shaded.

2

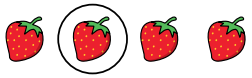

There are 4 equal parts.

There is 1 part circled.

$\frac{1}{4}$ is circled.

3

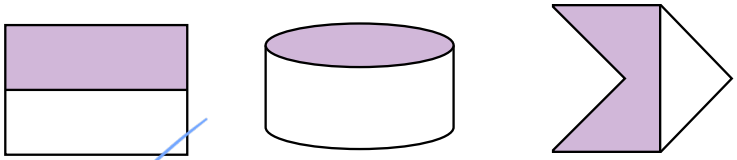

Tick the shape that has $\frac{1}{2}$ shaded.

4

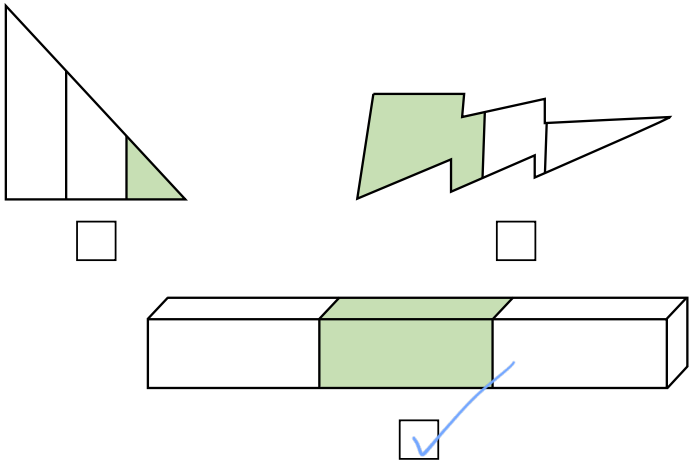

Tick the shape that has $\frac{1}{3}$ shaded.

© White Rose Maths 2019

5

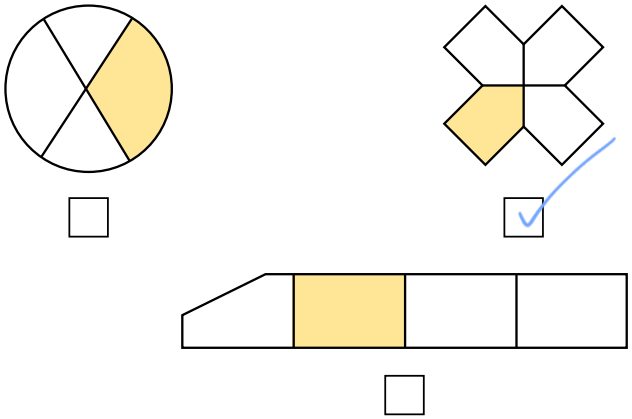

Tick the shapes that have $\frac{1}{4}$ shaded.

6

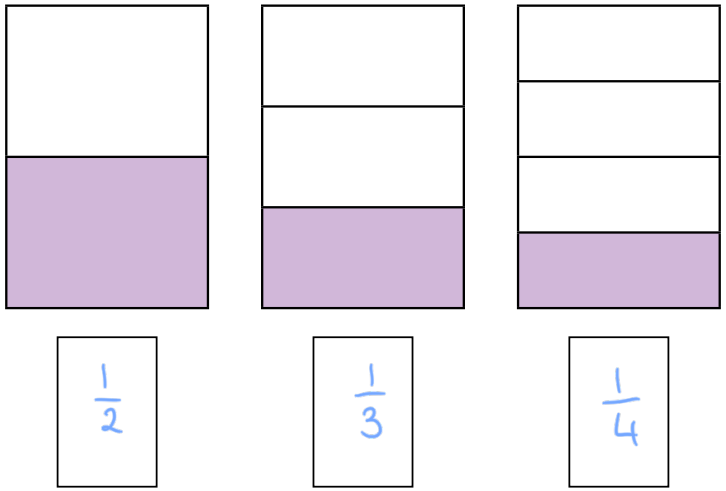

What fraction of each shape is shaded?

What is the same about the fractions?

What is different about them?

7 Here are some fractions.

$\frac{1}{2}$ $\frac{2}{3}$ $\frac{3}{4}$ $\frac{1}{4}$ $\frac{1}{3}$

Tick all the unit fractions.

Compare answers with a partner.

Can you think of any more unit fractions?

8

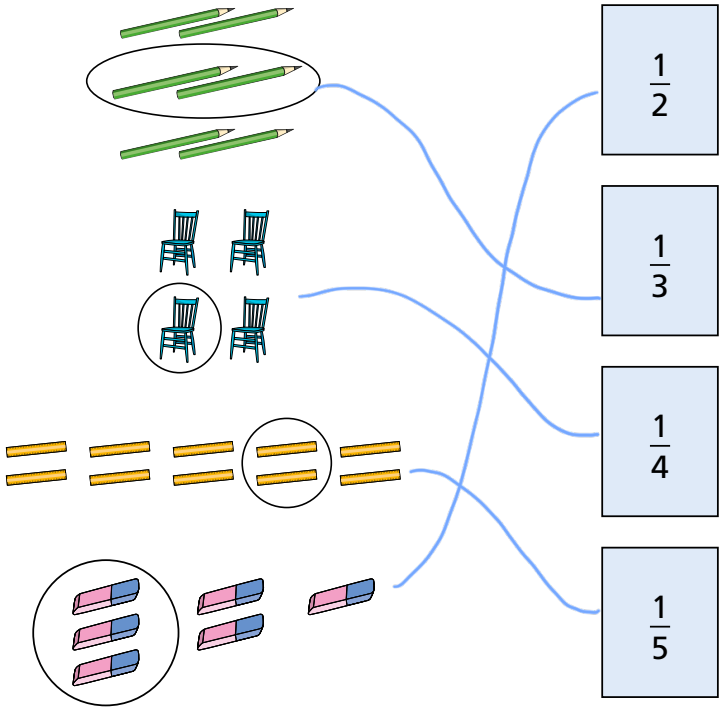

Match the objects to the unit fractions.

© White Rose Maths 2019