Make equal groups – grouping

1

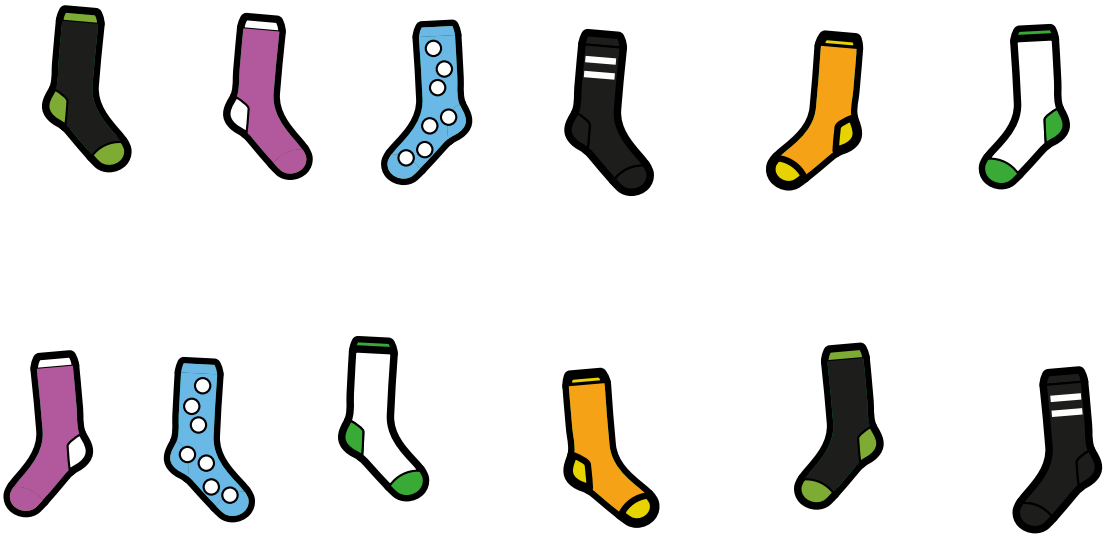

Here are some socks.

a) Draw lines to match the pairs of socks.

b) Complete the sentences.

There are ☐ socks altogether.

There are ☐ socks in each pair.

There are ☐ pairs of socks.

2

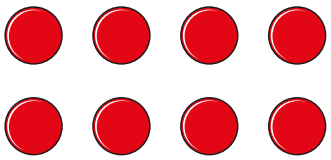

Here are some counters.

a) Circle groups of 2

b) Complete the sentences.

There are ☐ counters altogether.

There are ☐ equal groups of 2 counters.

3 Complete the sentences.

a)

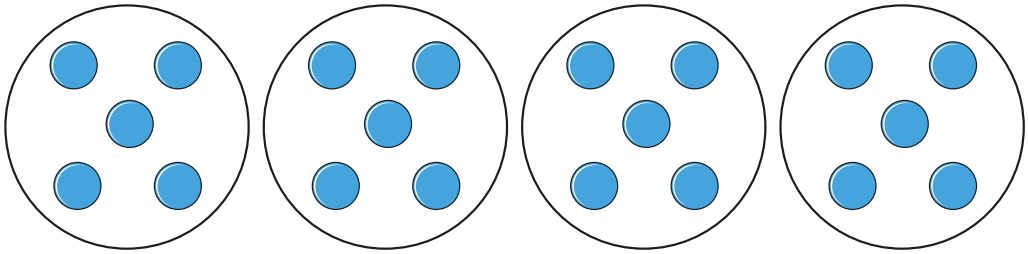

There are ☐ counters altogether.

There are ☐ equal groups of ☐ counters.

b)

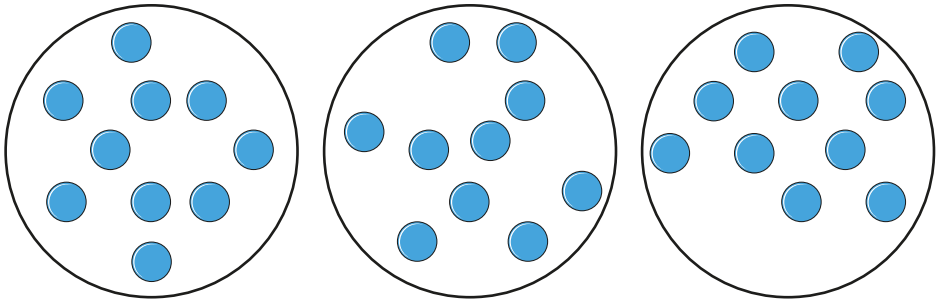

There are ☐ counters altogether.

There are ☐ equal groups of ☐ counters.

4 Use 30 counters.

a) How many equal groups of 2 can you make? ☐

b) How many equal groups of 5 can you make? ☐

c) How many equal groups of 10 can you make? ☐

Talk about your answers.

© White Rose Maths 2020