Make equal groups – sharing

1

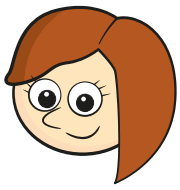

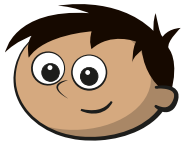

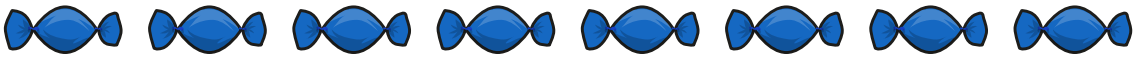

Rosie and Amir are sharing some sweets.

a) Draw lines to share the sweets equally.

b) How many sweets does each child get?

Each child gets ☐ sweets.

8 sweets shared equally between 2 is ☐

2

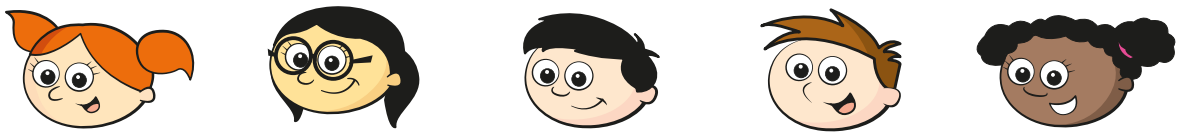

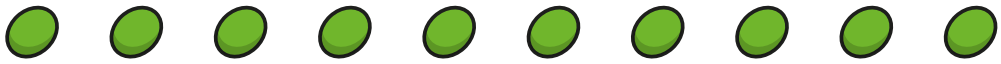

Five children share some grapes.

a) Draw lines to share the grapes equally.

b) How many grapes does each child get?

Each child gets ☐ grapes.

10 grapes shared equally between 5 is ☐

3

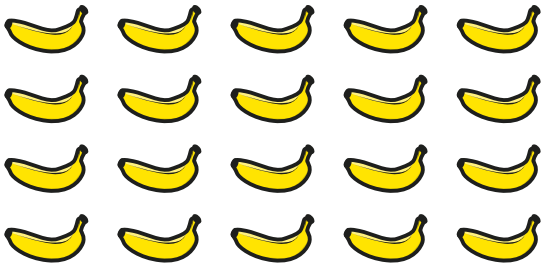

Ron needs to share 20 bananas between 5 boxes.

How many bananas will there be in each box?

20 bananas shared between 5 boxes is ☐

There will be ☐ bananas in each box.

4

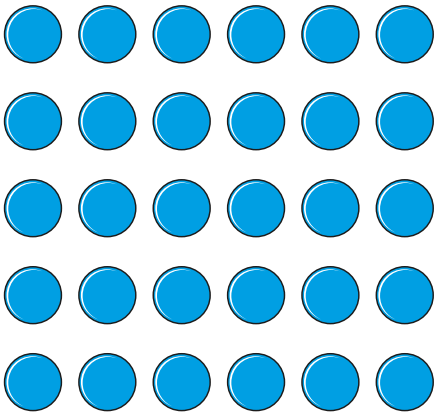

Use 30 counters.

a) Share the counters between 2 friends.

How many counters does each friend get?

b) Share the counters between 5 friends.

How many counters does each friend get?

c) Share the counters between 10 friends.

How many counters does each friend get?

© White Rose Maths 2020