Subtraction – crossing 10 (2)

1 Jack has 11 apples.

Mo has 5 apples.

Jack	11
Mo	5

How many more apples does Jack have than Mo?

Tick the number sentence that answers the question.

11 + 5 = 16 11 – 5 = 6 ✓

2 Eva has 13 sweets.

Teddy has 6 sweets.

How many more sweets does Eva have than Teddy?

13 – 6 = 7

Eva has 7 more sweets than Teddy.

3

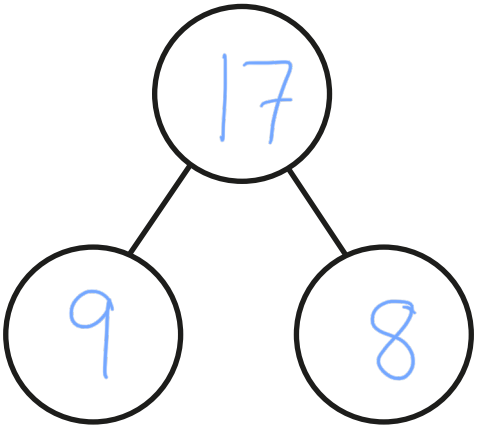

There are 17 animals on a farm.

There are 9 horses.

The rest of the animals are sheep.

a) How many sheep are there?

17 – 9 = 8

There are 8 sheep.

4

4	6	9

a) Choose two cards to complete the subtraction.

e.g. 1 6 – 4 = 12

b) How many different subtractions can you make?

Work out the answer to each one.

© White Rose Maths 2019